Rossmoyne Senior High School

Semester One Examination, 2018

Question/Answer booklet

MATHEMATICS SPECIALIST UNIT 3

Section One: Calculator-free

SOLUTIONS

Student number: In figures

In words _____

Your name _____

Time allowed for this section

Reading time before commencing work: five minutes
Working time: fifty minutes

Materials required/recommended for this section

To be provided by the supervisor
This Question/Answer booklet
Formula sheet

To be provided by the candidate
Standard items: pens (blue/black preferred), pencils (including coloured), sharpener, correction fluid/tape, eraser, ruler, highlighters

Special items: nil

Important note to candidates

No other items may be taken into the examination room. It is **your** responsibility to ensure that you do not have any unauthorised material. If you have any unauthorised material with you, hand it to the supervisor **before** reading any further.

Structure of this paper

Section	Number of questions available	Number of questions to be answered	Working time (minutes)	Marks available	Percentage of examination
Section One: Calculator-free	8	8	50	53	35
Section Two: Calculator-assumed	13	13	100	97	65
				Total	100

Instructions to candidates

1. The rules for the conduct of examinations are detailed in the school handbook. Sitting this examination implies that you agree to abide by these rules.

2. Write your answers in this Question/Answer booklet.

3. You must be careful to confine your response to the specific question asked and to follow any instructions that are specified to a particular question.

4. Supplementary pages for the use of planning/continuing your answer to a question have been provided at the end of this Question/Answer booklet. If you use these pages to continue an answer, indicate at the original answer where the answer is continued, i.e. give the page number.

5. Show all your working clearly. Your working should be in sufficient detail to allow your answers to be checked readily and for marks to be awarded for reasoning. Incorrect answers given without supporting reasoning cannot be allocated any marks. For any question or part question worth more than two marks, valid working or justification is required to receive full marks. If you repeat any question, ensure that you cancel the answer you do not wish to have marked.

6. It is recommended that you do not use pencil, except in diagrams.

7. The Formula sheet is not to be handed in with your Question/Answer booklet.

Section One: Calculator-free **35% (53 Marks)**

This section has **eight (8)** questions. Answer **all** questions. Write your answers in the spaces provided.

Working time: 50 minutes.

Question 1

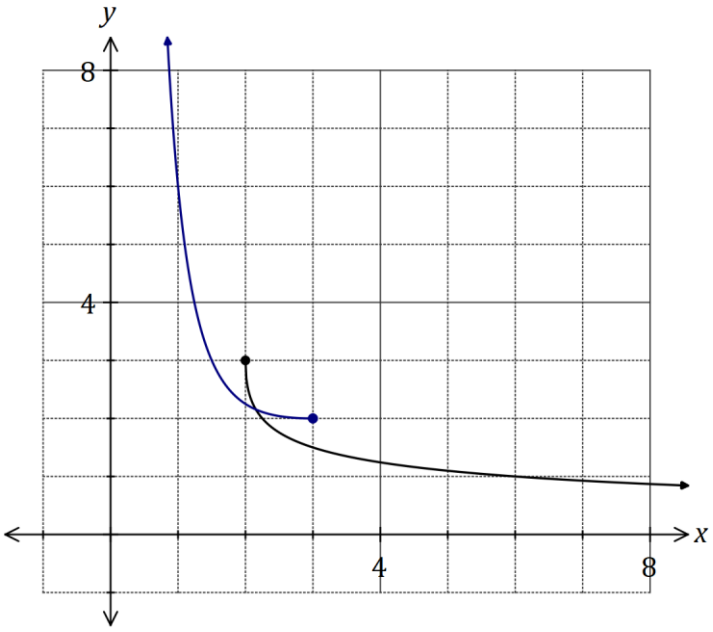

(6 marks)

The graph of $y = f(x)$ is shown below, where f is defined by $(x) = \dfrac{3}{1+\sqrt{x-2}}$.

(a) Sketch the graph of $y = f^{-1}(x)$ on the same axes. (2 marks)

Solution
See graph
Specific behaviours
✓ reflection in $y = x$
✓ starts at $(3,2)$ and through $(1,6)$

(b) Determine the defining rule for $y = f^{-1}(x)$ and state its domain. (4 marks)

Solution
$1+\sqrt{y-2} = \dfrac{3}{x}$
$y = f^{-1}(x) = \left(\dfrac{3}{x} - 1\right)^2 + 2$
$D_{f^{-1}}$: $0 < x \leq 3$
Specific behaviours
✓ inverts variables and starts to rearrange
✓ correct inverse
✓ correct upper and lower bound 'values'
✓ correct upper and lower bound inequality signs

Question 2 **(7 marks)**

The solutions to the equation $z^3 - w = 0$ are of the form $z = r\,cis\,\theta$, where $z, w \in \mathbb{C},\ r > 0$ and $-\pi < \theta \leq \pi$. One of the solutions is $z = 3\,cis\left(-\frac{\pi}{2}\right)$.

(a) Determine the complex number w in polar form. (2 marks)

Solution
$w = z^3 = \left[3\,\text{cis}\left(-\frac{\pi}{2}\right)\right]^3 = 27\,\text{cis}\left(-\frac{3\pi}{2}\right) = 27\,\text{cis}\frac{\pi}{2}$
Specific behaviours
✓ Recognises w = z^3 ✓ Applies de'Moivre's theorem

(b)

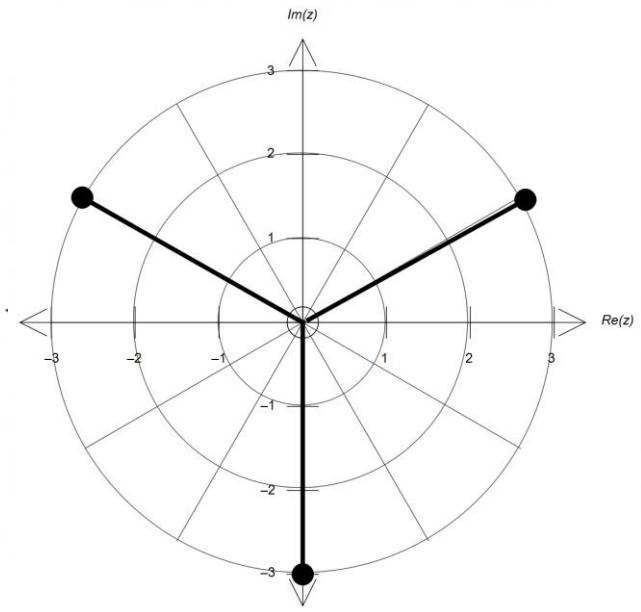

Sketch all solutions on the polar grid provided below. (2 marks)

✓ magnitude = 3

✓ $\frac{2\pi}{3}$ radians apart

(c) The solutions form the outline of a regular shape.
Determine the exact perimeter of this regular shape. (3 marks)

Solution
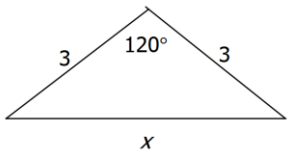 $x^2 = 9 + 9 - 2(9)\cos 120°$ $\therefore x = 3\sqrt{3}$ $\therefore$ perimeter $= 9\sqrt{3}$ units,
Specific behaviours
✓ Applies cosine rules ✓ Solves for x (accept $\sqrt{27}$) ✓ Determines perimeter (accept $3\sqrt{27}$)

Question 3 **(7 marks)**

Consider $f(z) = 3z^3 + 2z^2 + 15z + 10$, where z is a complex number.

(a) Determine, with reasons, which of the following are factors of $f(z)$.

(i) $z + 2$. (2 marks)

Solution
$f(-2) = -24 + 8 - 30 + 10 = -36$ $z + 2$ is NOT a factor since $f(-2) \neq 0$
Specific behaviours
✓ evaluates $f(-2)$ with evidence ✓ reason

(ii) $z - \sqrt{5}\,i$. (2 marks)

Solution
$f(\sqrt{5}i) = 3 \times 5\sqrt{5}i^3 + 2 \times 5i^2 + 15\sqrt{5}i + 10$ $= -15\sqrt{5}i - 10 + 15\sqrt{5}i + 10$ $= 0$ $z - \sqrt{5}i$ is a factor since $f(\sqrt{5}i) = 0$
Specific behaviours
✓ evaluates $f(\sqrt{5}i)$ with evidence ✓ reason

(b) Solve the equation $f(z) = 0$. (3 marks)

Solution
Second factor is $z + \sqrt{5}i$ $f(z) = (z - \sqrt{5}i)(z + \sqrt{5}i)(az + b)$ $= (z^2 + 5)(az + b)$ $= (z^2 + 5)(3z + 2)$ $f(z) = 0 \Rightarrow z = \pm\sqrt{5}i, \quad z = -\frac{2}{3}$
Specific behaviours
✓ indicates conjugate factor ✓ factorises $f(z)$ ✓ all three solutions

Question 4 **(10 marks)**

The points A, B and C have position vectors $(1, 0, -2)$, $(p, -2, 1)$ and $(2, -1, 0)$ respectively.

(a) Determine the vector equation for the line through A and C, in the form $\boldsymbol{r} = \boldsymbol{a} + \lambda \boldsymbol{b}$. (2 marks)

Solution
$\overrightarrow{AC} = \overrightarrow{OC} - \overrightarrow{OA} = (1, -1, 2)$ $\mathbf{r} = (1, 0, -2) + \lambda(1, -1, 2)$
Specific behaviours
✓ direction of line ✓ vector equation

(b) Determine, in terms of p, the Cartesian equation of the plane containing A, B and C. (5 marks)

Solution
$\overrightarrow{AB} = \overrightarrow{OB} - \overrightarrow{OA} = (p - 1, -2, 3)$ $\mathbf{n} = \overrightarrow{AB} \times \overrightarrow{AC} = \begin{pmatrix} p-1 \\ -2 \\ 3 \end{pmatrix} \times \begin{pmatrix} 1 \\ -1 \\ 2 \end{pmatrix} = \begin{pmatrix} -1 \\ 5-2p \\ 3-p \end{pmatrix}$ $\mathbf{n} \cdot \overrightarrow{OA} = -1 + 2p - 6 = 2p - 7$ $-x + (5 - 2p)y + (3 - p)z = 2p - 7$
Specific behaviours
✓ second vector in plane ✓ uses cross product ✓ normal vector ✓ constant ✓ Cartesian equation

(c) The line with equation $\mathbf{r} = (3, -5, 6) + \mu(2, q, -12)$ is perpendicular to the plane containing A, B and C. Determine the values of the constants p and q. (3 marks)

Solution
$(2, q, -12) = k(-1, 5 - 2p, 3 - p) \Rightarrow k = -2$ $-12 = -2(3 - p) \Rightarrow p = -3$ $q = -2\big(5 - 2(-3)\big) = -22$
Specific behaviours
✓ indicates normal and line direction parallel ✓ value of p ✓ value of q

Question 5 **(6 marks)**

(a) Solve this system of equations. (3 marks)

$$x + y + 2z = 1$$
$$4x + y - z = 7$$
$$3x - y + z = 14$$

Solution
$Eq(2) + Eq(3) \Rightarrow\ 7x = 21 \Rightarrow x = 3$ $Eq(1) + Eq(3) \Rightarrow 4(3) + 3z = 15 \Rightarrow z = 1$ $3 + y + 2(1) = 1 \Rightarrow y = -4$ $x = 3, \quad y = -4, \quad z = 1$
Specific behaviours
✓ eliminates one variable using appropriate technique ✓ value of one variable ✓ values of second and third variables

(b) Determine the value of constant a so that the following system of equations does not have a unique solution and give a brief geometric interpretation of the system of equations with this value. (3 marks)

$$x + y + 2z = 1$$
$$4x + y - z = 7$$
$$ax - y + z = 14$$

Solution
$Eq(2) + Eq(3) \Rightarrow\ (4 + a)x = 21$ $a = -4\ \ (\text{Since } 0x = 21 \text{ impossible})$ Two parallel planes cut by the third non-parallel plane.
Specific behaviours
✓ adds second and third equations ✓ states value of a ✓ indicates parallel planes

Question 6

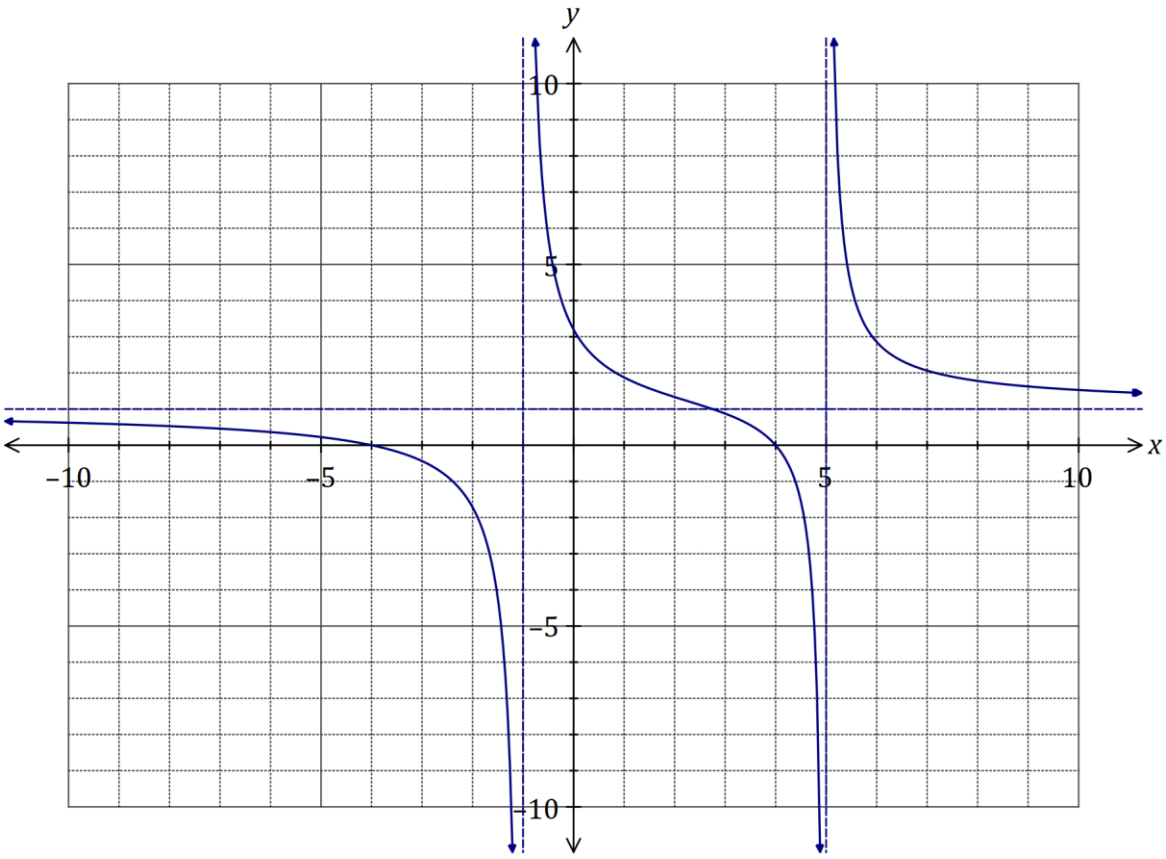

(6 marks)

The graph of $y = \dfrac{(x+4)(x-4)}{x^2 - 4x - 5}$ has no stationary points. Sketch the graph.

Solution
See graph
Specific behaviours
✓ indicates vertical asymptotes $x = -1, x = 5$
✓ indicates horizontal asymptote $y = 1$
✓ through $(-4, 0)$ and correct curvature for $x < -1$
✓ through $(4, 0)$ and $(0, 3.2)$
✓ correct curvature for $-1 < x < 5$
✓ close to $(7, 2)$ and correct curvature for $x > 5$

Question 7 **(5 marks)**

The complex numbers u and w satisfy the equations $u - w = 6i$ and $uw = 13$.

Solve the equations for u and w, giving your solution(s) in the form $a + bi$, where a and b are real.

Solution
$u = w + 6i \Rightarrow w(w + 6i) = 13$ $w^2 + 6iw = 13$ $(w + 3i)^2 - (3i)^2 = 13$ $(w + 3i)^2 = 4$ $w = \pm 2 - 3i$ $w = 2 - 3i$, $u = 2 + 3i$ or $w = -2 - 3i$, $u = -2 + 3i$
Specific behaviours
✓ eliminates u or w to form quadratic ✓ completes square or applies quadratic formula ✓ solves quadratic correctly ✓ states one pair of solutions ✓ states second pairs of solutions

Question 8 **(6 marks)**

A function is defined by $(x) = \dfrac{5-x}{(5x+8)(2x-3)}$.

(a) State the natural domain of $f(x)$. (1 mark)

Solution
$\left\{x : x \in \mathbb{R}, x \neq -\frac{8}{5}, x \neq \frac{3}{2}\right\}$
Specific behaviours
✓ indicates exceptions

(b) State the equations of all asymptotes of the graph of $y = x \cdot f(x)$. (2 marks)

Solution

$$x \cdot f(x) = \frac{x(5-x)}{(5x+8)(2x-3)}$$

Vertical:

$$x = -\frac{8}{5}, x = \frac{3}{2}$$

Horizontal:

$$x \to \infty, x \cdot f(x) \to -\frac{x^2}{10x^2} \to -\frac{1}{10} \Rightarrow y = -\frac{1}{10}$$

Specific behaviours

✓ both vertical asymptotes
✓ horizontal asymptote
(penalise if not given as equation)

(c) The graph of $y = \dfrac{1}{f(x)}$ has an asymptote with equation $y = ax + b$. Determine the values of the constants a and b. (3 marks)

Solution

$$\frac{1}{f(x)} = \frac{(5x+8)(2x-3)}{5-x}$$
$$= \frac{-10x^2 - x + 24}{x-5}$$
$$= -10x - 51 - \frac{231}{x-5}$$

$$a = -10, b = -51$$

Specific behaviours

✓ correct expansion of numerator and denominator
✓ value of a
✓ value of b

End of questions

Supplementary page

Question number: _____

© 2018 WA Exam Papers. Rossmoyne Senior High School has a non-exclusive licence to copy and communicate this document for non-commercial, educational use within the school. No other copying, communication or use is permitted without the express written permission of WA Exam Papers. SN085-114-3.